Name: _____ Class: _____ Date:_____

MOON PHASES

In the blank circle, draw the moon phase as we would see it from Earth.
Write the name of the moon phase on the line.
* not drawn to scale *

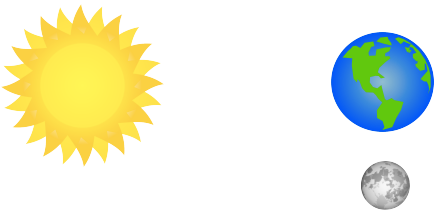

_____

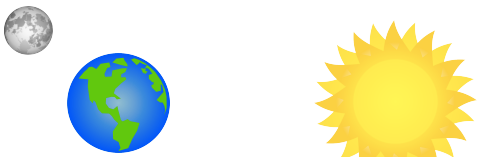

_____

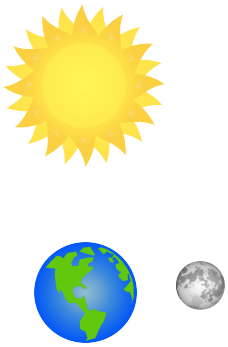

_____

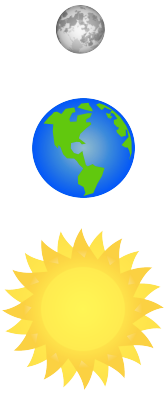

_____

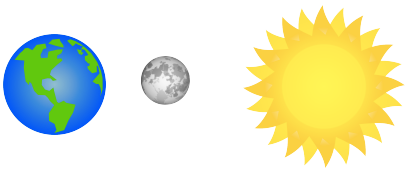

_____

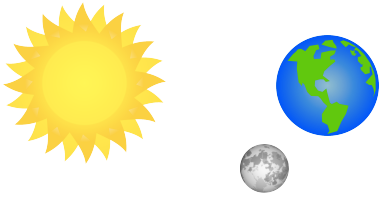

_____

Name: answer key Class: _____ Date:_____

MOON PHASES

In the blank circle, draw the moon phase as we would see it from Earth.
Write the name of the moon phase on the line.
* not drawn to scale *

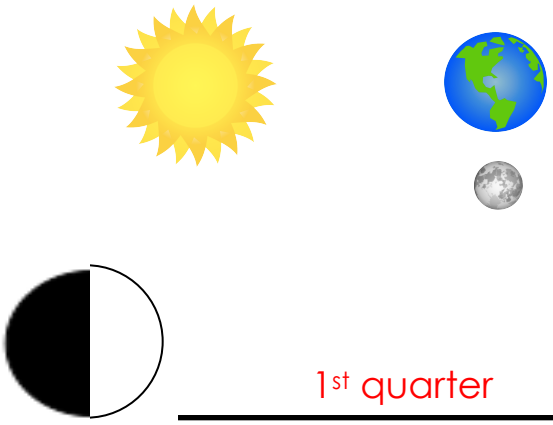

1st quarter

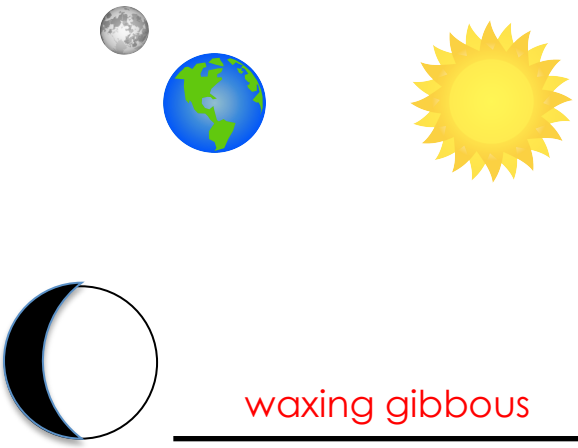

waxing gibbous

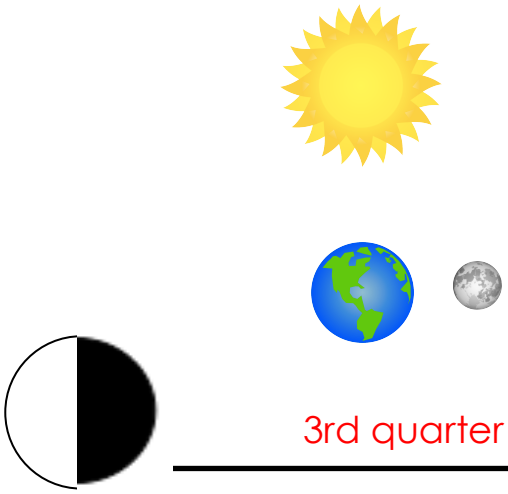

3rd quarter

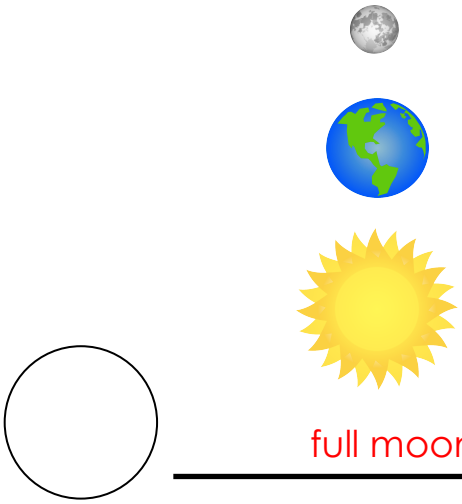

full moon

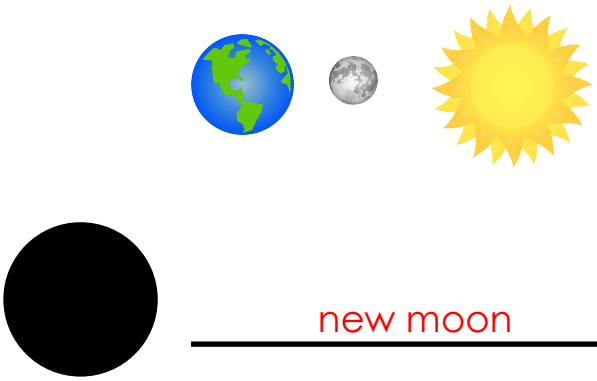

new moon

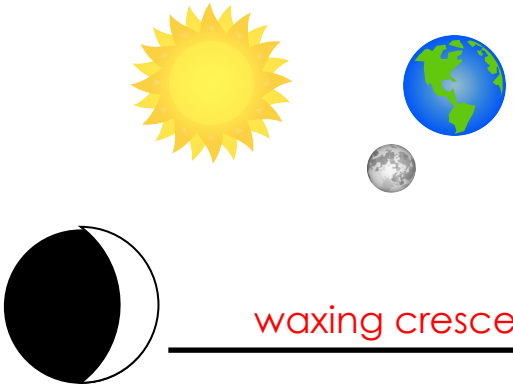

waxing crescent