Time

Clock

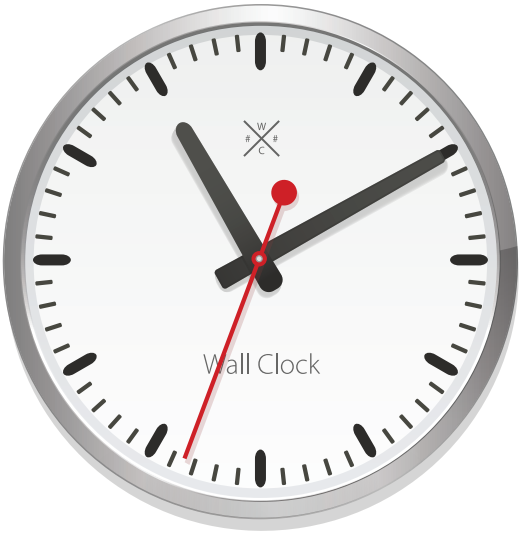

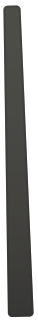

Minute hand

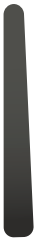

Hour hand

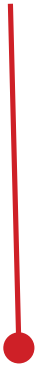

Second hand

Write down the name of hands

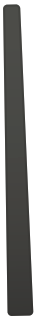

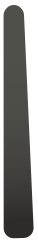

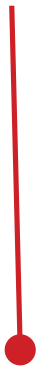

_____ _____ _____

_____ _____ _____

Time

Telling Time: O’ clock

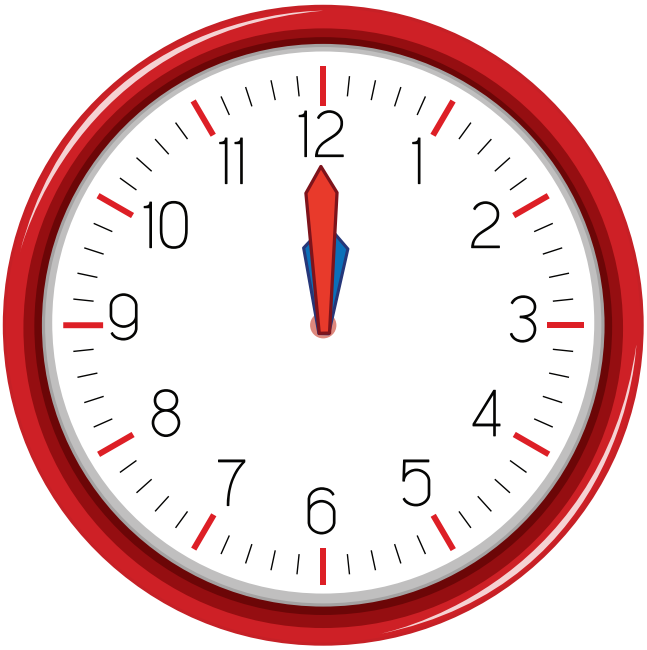

12:00

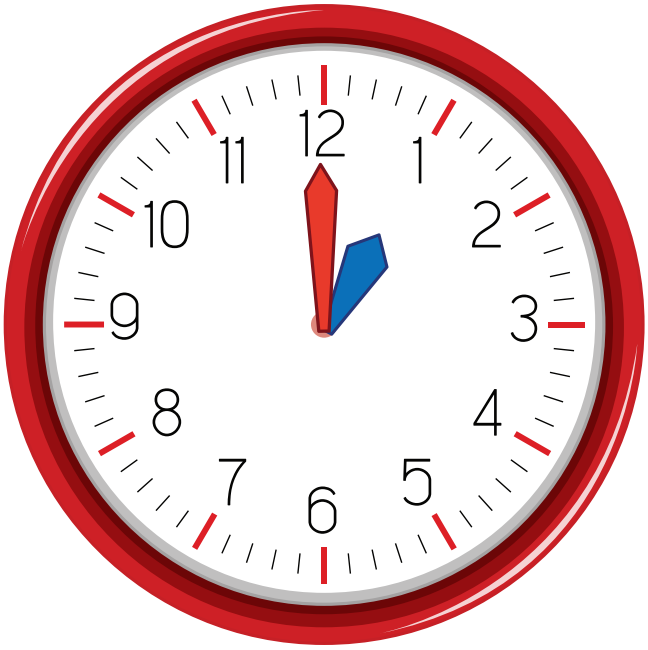

1:00

Time

Telling Time: O’ clock

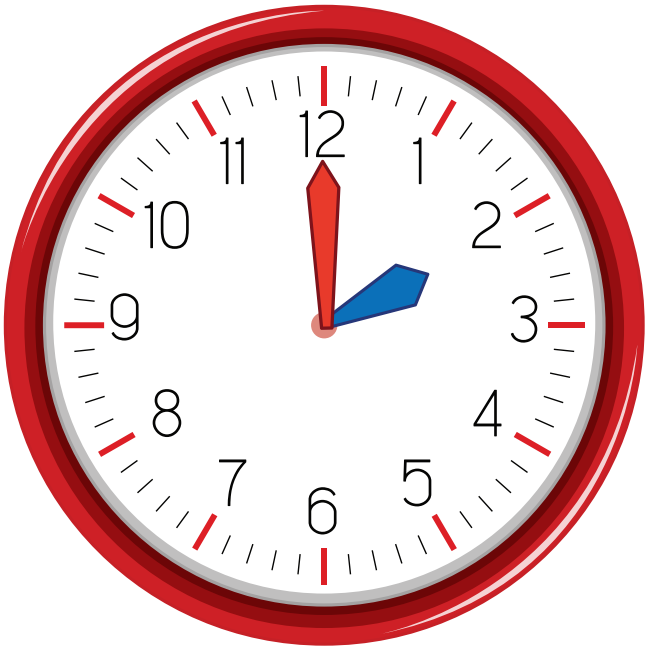

2:00

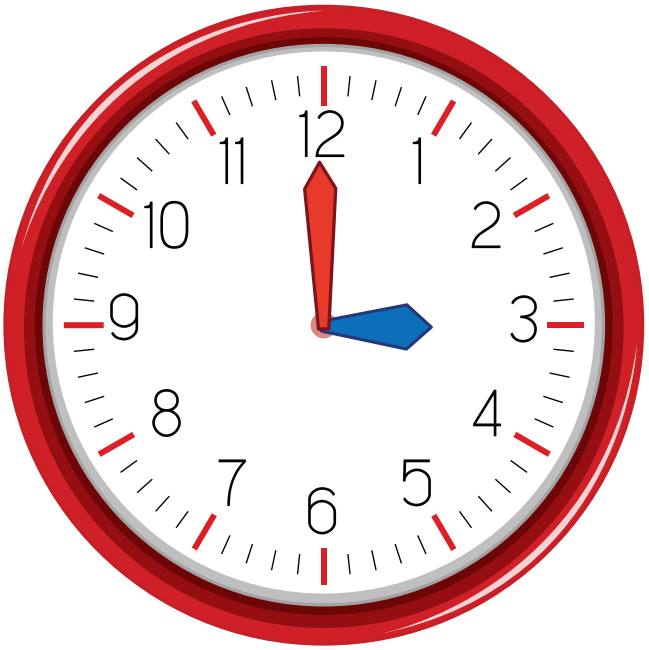

3:00

Time

Telling Time: O’ clock

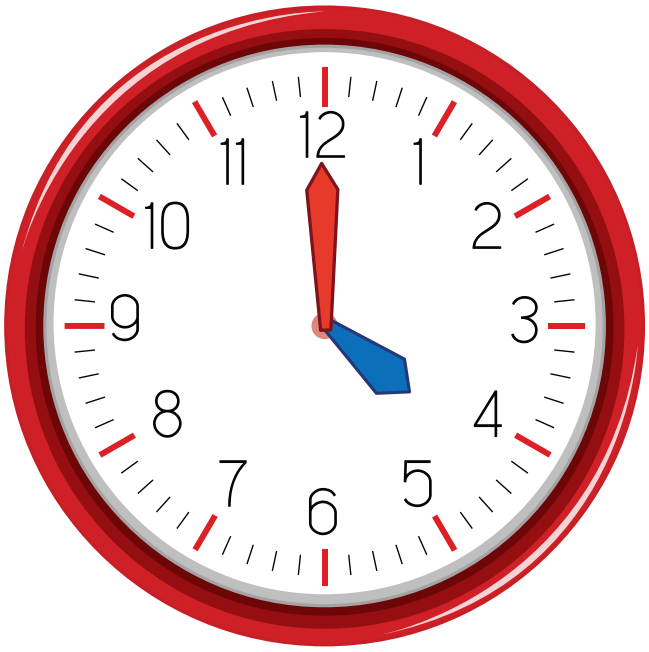

4:00

5:00

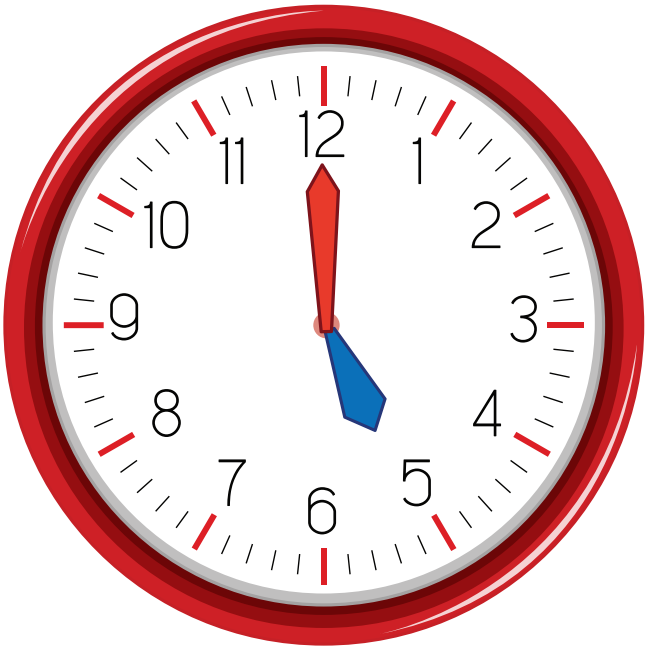

Time

Telling Time: O’ clock

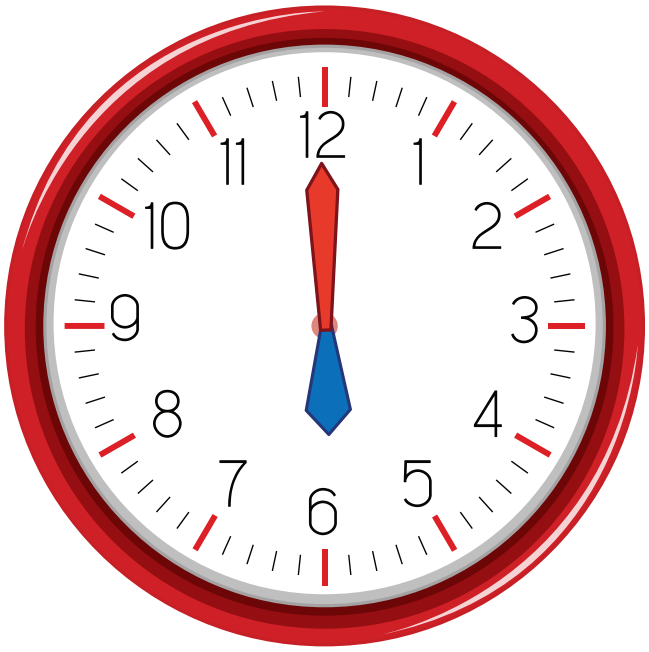

6:00

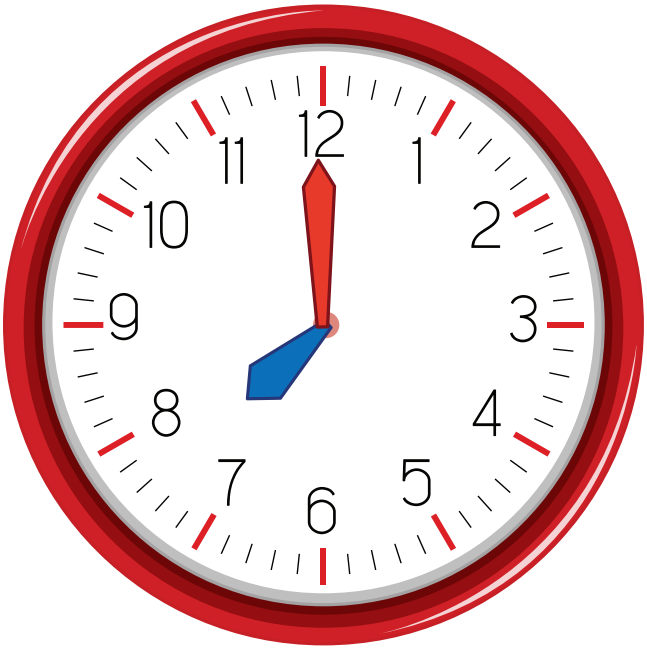

7:00

Time

What time is it?

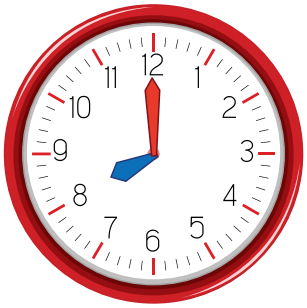

_____

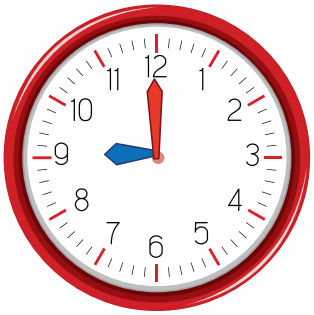

_____

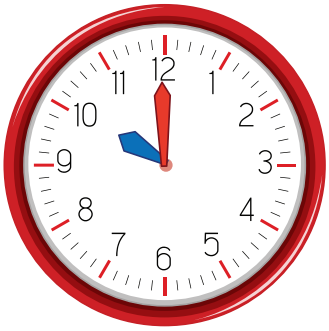

_____

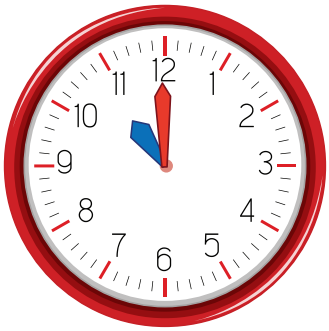

_____

Time

Telling Time on the Quarter

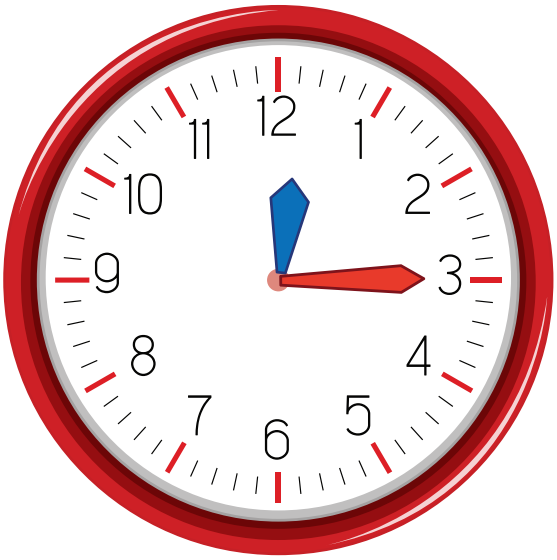

12:15

1:15

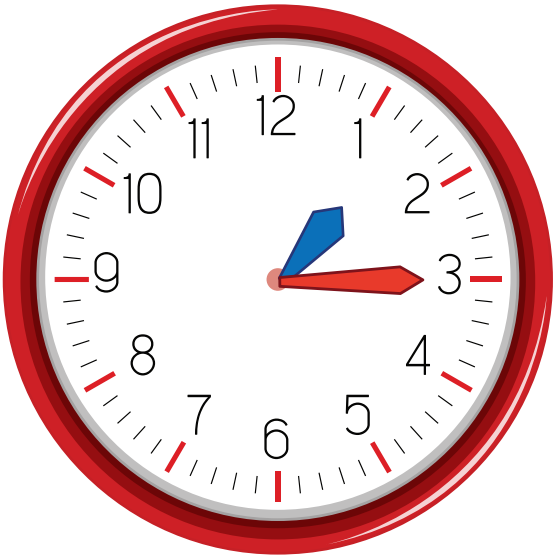

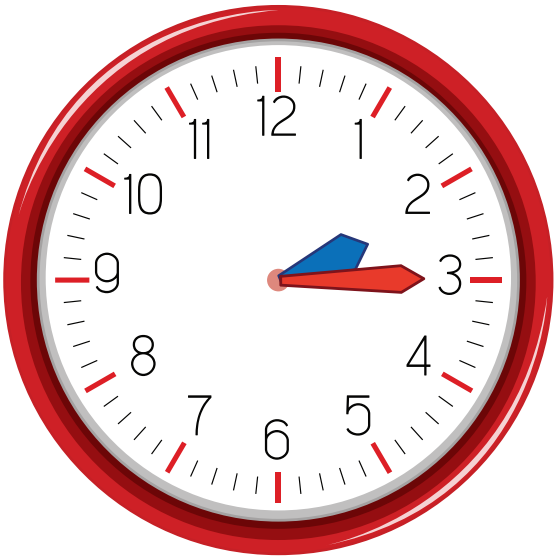

Time

Telling Time on the Quarter

2:15

3:15

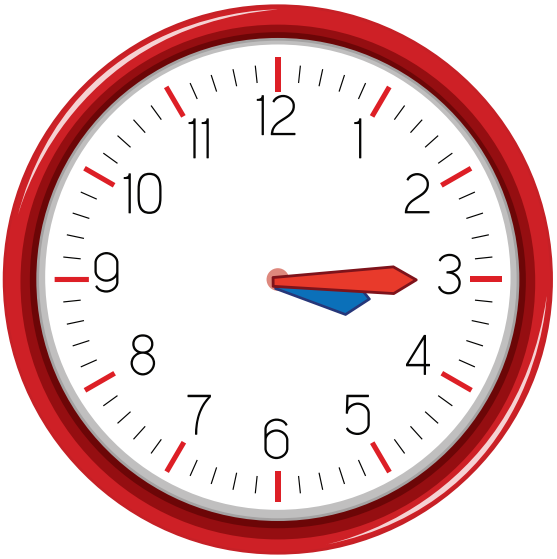

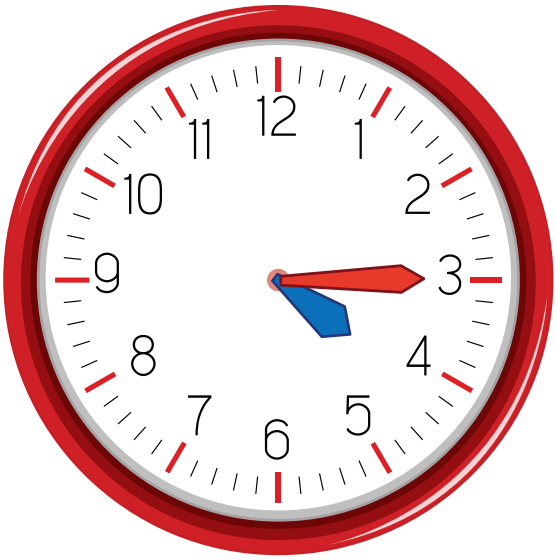

Time

Telling Time on the Quarter

4:15

5:15

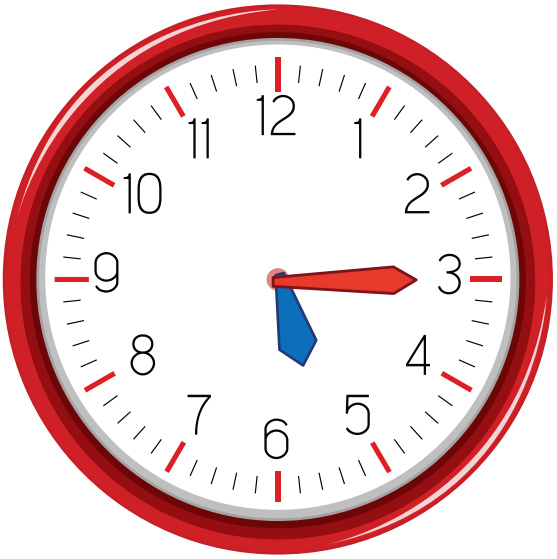

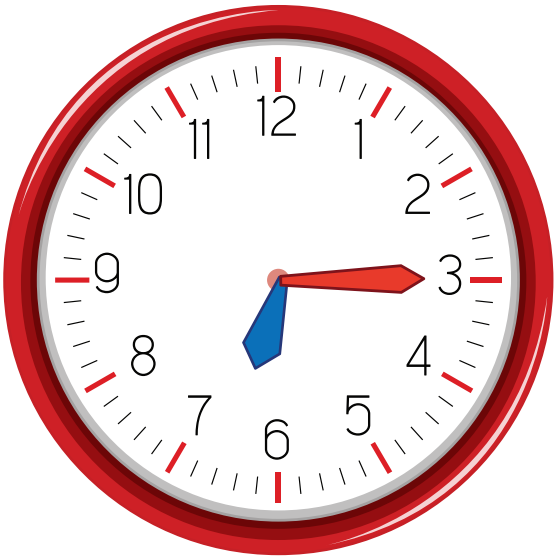

Time

Telling Time on the Quarter

6:15

7:15

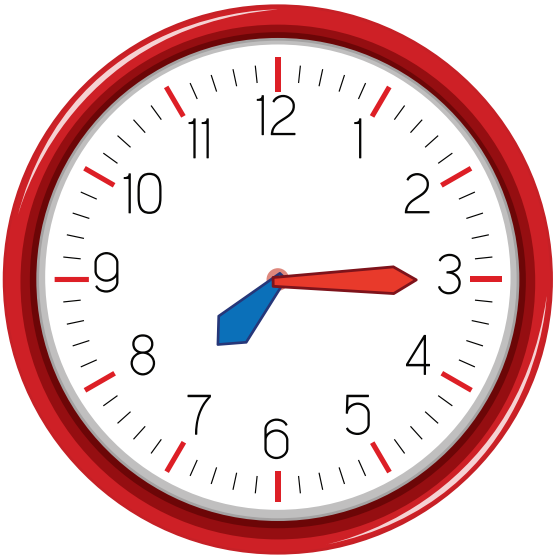

Time

What time is it?

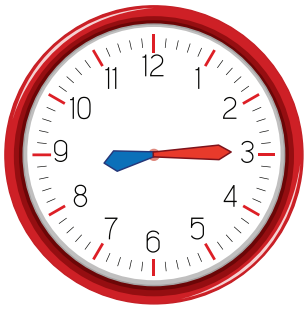

_____

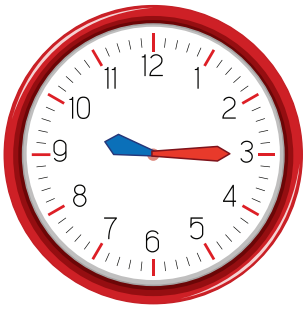

_____

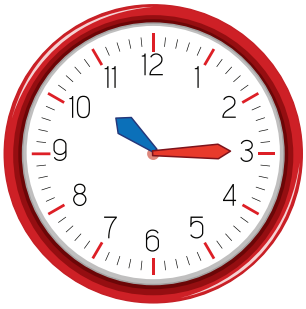

_____

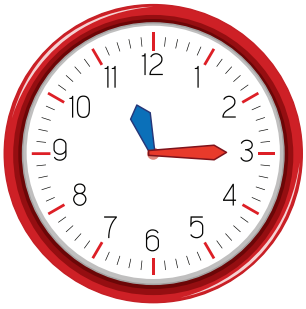

_____