Name _____

Time to 5 Minutes

Essential Question How do you tell and show time to five minutes?

Common Core **Measurement and Data—2.MD.C.7**

MATHEMATICAL PRACTICES

MP4, MP6, MP8

Listen and Draw

Real World

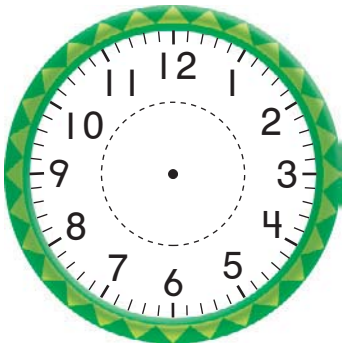

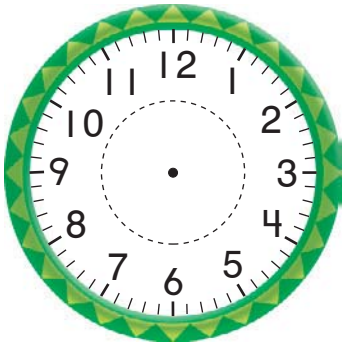

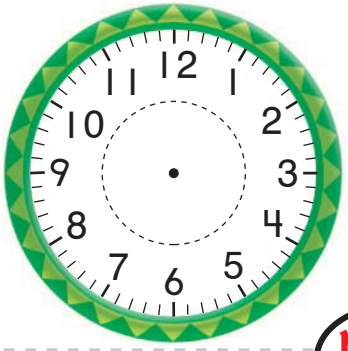

Draw the hour hand and the minute hand to show the time.

Math Talk MATHEMATICAL PRACTICES 6

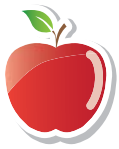

Describe where the minute hand points to show half past the hour.

FOR THE TEACHER • Read the following story and have children draw the hour and minute hands to show each time. Sofia goes to music at 10:30. She goes to the playground at 11:00. She eats lunch at 11:30. Show the times Sofia does these things.

© Houghton Mifflin Harcourt Publishing Company

Model and Draw

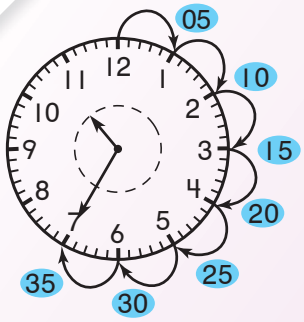

What does it mean when the minute hand points to the 7?

Count by fives until you reach the 7.

Remember:
The minute hand moves from one number to the next in 5 minutes.

The hour hand points between the 10 and the 11. The minute hand points to the 7.

The time is 10:35.

There are 60 minutes in 1 **hour**.

Share and Show

MATH BOARD

Look at the clock hands. Write the time.

1.

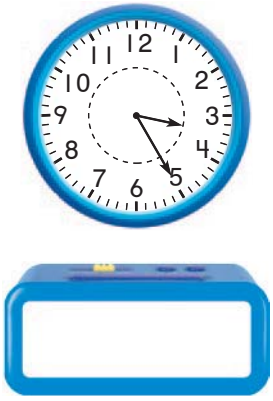

2.

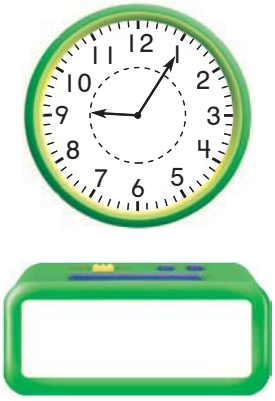

3.

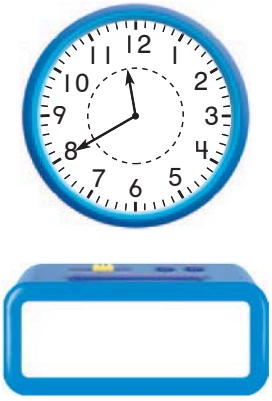

4.

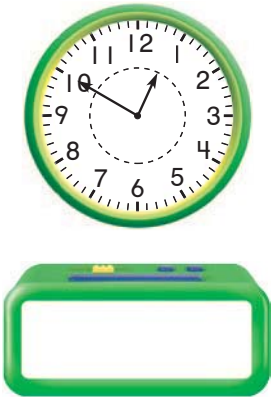

5.

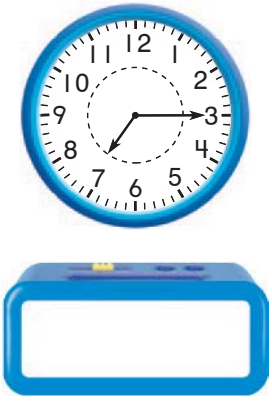

6.

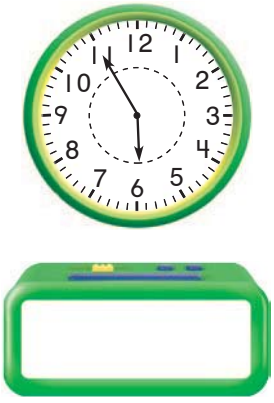

© Houghton Mifflin Harcourt Publishing Company

Name _____

On Your Own

Look at the clock hands. Write the time.

7.

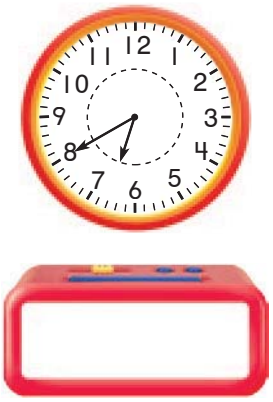

8.

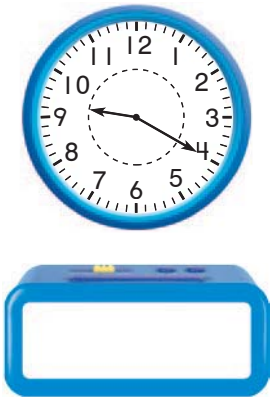

9.

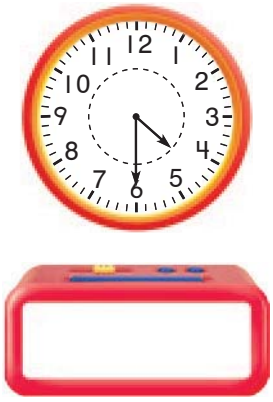

10.

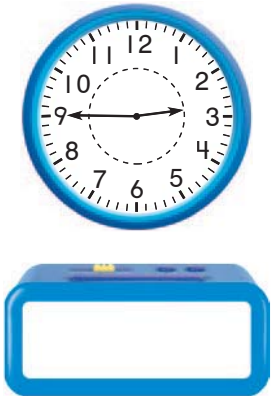

11.

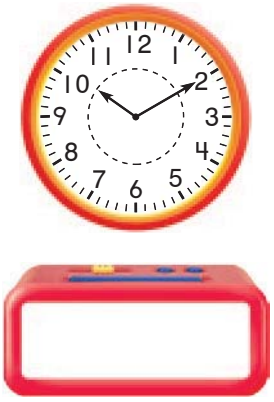

12.

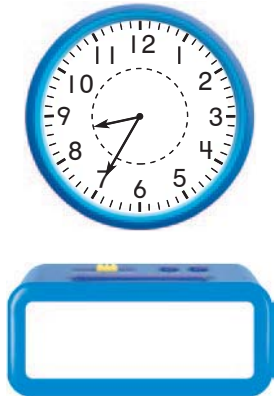

MATHEMATICAL PRACTICE 4 **Use Models** Look at the time. Draw the minute hand to show the same time.

13.

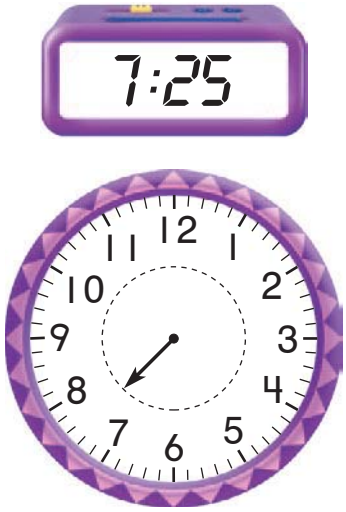

14.

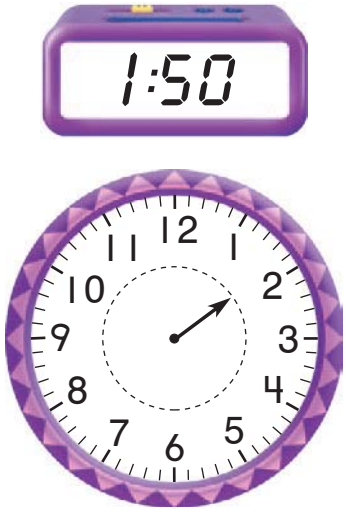

15.

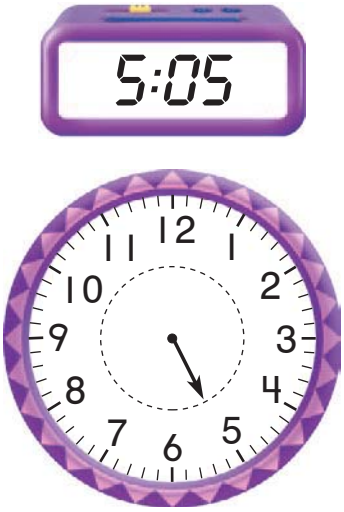

© Houghton Mifflin Harcourt Publishing Company

Problem Solving • Applications Real World

WRITE Math

Draw the clock hands to show the time. Then write the time.

16.

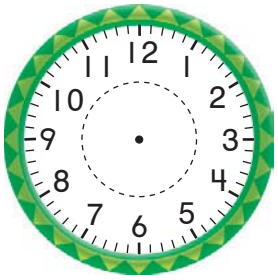

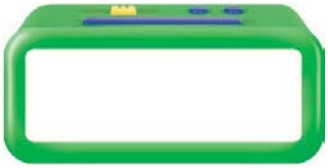

THINK SMARTER My hour hand points between the 8 and the 9. In 35 minutes it will be the next hour. What time is it?

Math on the Spot

17. GO DEEPER Mr. Brady fixes broken computers. Look at the start and finish times for his work on one computer. How many minutes did he work on the computer?

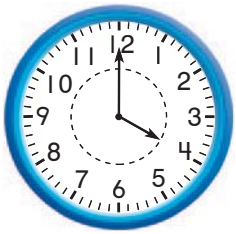

Start

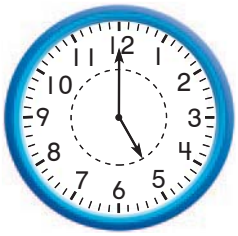

Finish

_____ minutes

18.

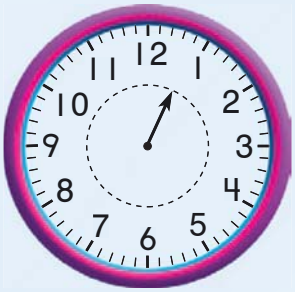

THINK SMARTER Angel eats lunch at 12:45. Angel spent 10 minutes eating lunch. Draw the minute hand on the clock to show when Angel finished eating. Write the time.

_____ : _____

TAKE HOME ACTIVITY • Have your child draw a large blank clock face and use two pencils as clock hands to show some different times.

© Houghton Mifflin Harcourt Publishing Company

Name _____

Time to 5 Minutes

Common Core **COMMON CORE STANDARD—2.MD.C.7**
Work with time and money.

Look at the clock hands. Write the time.

1.

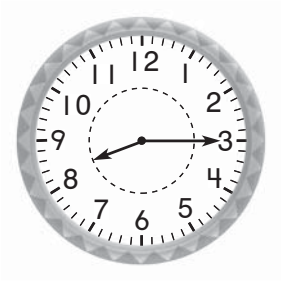

2.

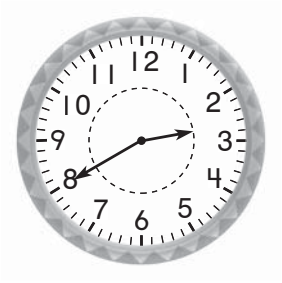

3.

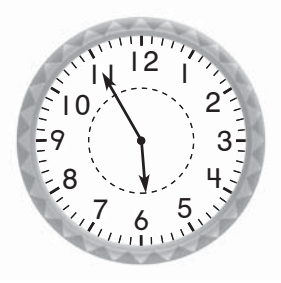

Problem Solving Real World

Draw the minute hand to show the time. Then write the time.

4.

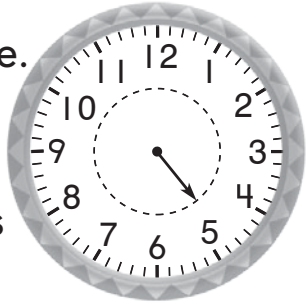

My hour hand points between the 4 and the 5. My minute hand points to the 9. What time do I show?

5. WRITE Math Draw a clock showing 2:50. Explain how you know where the clock hands point.

_____

_____

_____

© Houghton Mifflin Harcourt Publishing Company

Lesson Check (2.MD.C.7)

1.

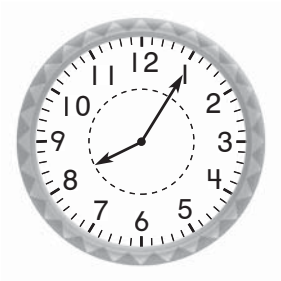

What is the time on this clock?

_____

2.

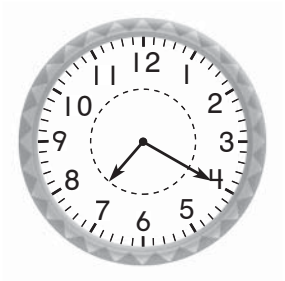

What is the time on this clock?

_____

Spiral Review (2.OA.A.1, 2.OA.B.2, 2.NBT.A.1a, 2.NBT.A.1b)

3. What is the sum?

$1 + 6 + 8 =$ ____

4. Which number has the same value as 30 tens?

_____

5. Steven has 3 rows of toys. There are 4 toys in each row. How many toys are there?

____ toys

6.

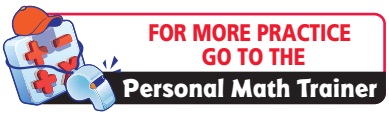

Jill has 14 buttons. She buys 8 more buttons. How many buttons does Jill have?

$$\begin{array}{r} 14 \\ +\ 8 \\ \hline \end{array}$$

buttons

© Houghton Mifflin Harcourt Publishing Company